Questions	Answers
31 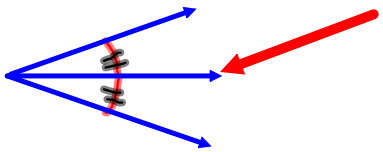	angle bisector
32 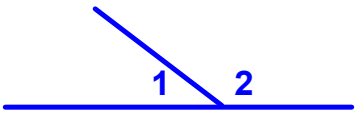	180 degrees Supplementary Angles
33 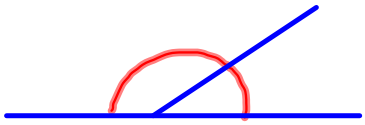	Linear Pair
34 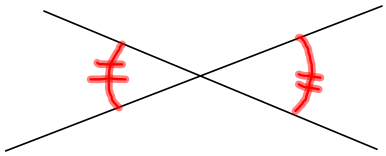	Vertical Angles
35 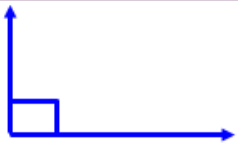	Right Angles
36 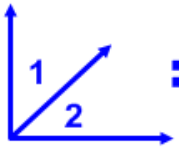 = 90°	Complementary Angles
37 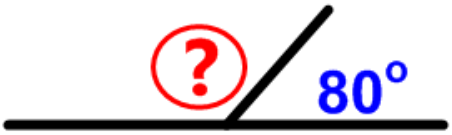	100°
38 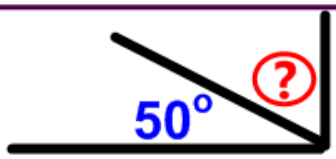	40°
39 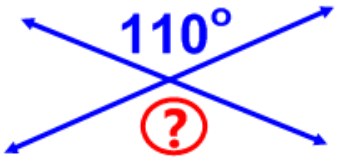	110°
40 $-(x+3)$	$-x-3$