	Card Says:	*Your Answer:*
41	$\parallel$	parallel lines
42	$\perp$	perpendicular lines
43	$\cong$	congruent
44	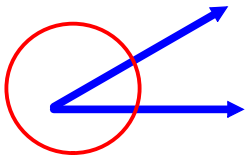	vertex
45	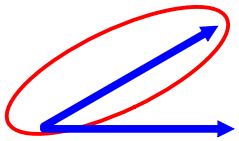	side
46	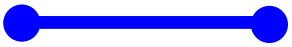	line segment
47	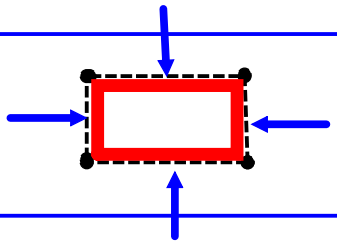	perimeter
48	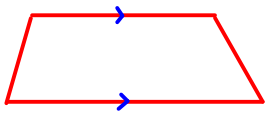	trapezoid
49	has <u>exactly</u> one pair of parallel lines	trapezoid
50	Formula for Perimeter	2L + 2W