Questions	Answers
51 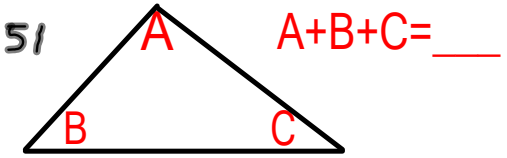	180^{0}
52 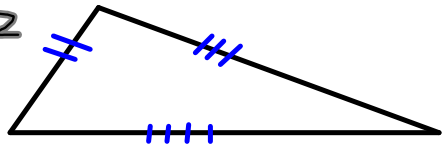	Scalene triangle
53 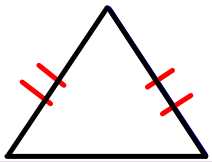	Isosceles Triangle
54 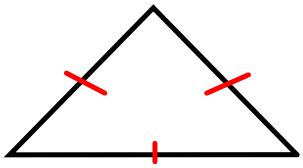	**Equilateral Triangle**
55 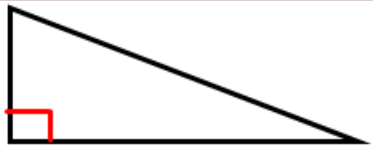	**Right Triangle**
56 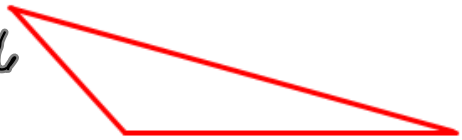	Obtuse Triangle
57 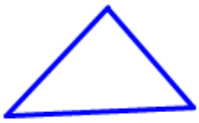	Acute Triangle
58 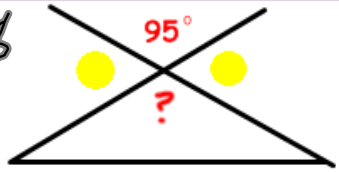	95^{0}
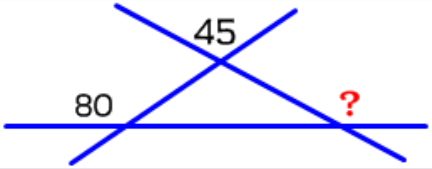	145^{0}
60 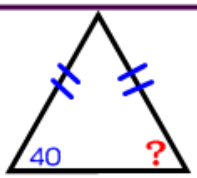	40^{0}